# Properties of Shapes

Challenge Cards

twinkl

Properties of Shapes

Challenge Cards

twinkl

Properties of Shapes

Challenge Cards

twinkl

Properties of Shapes

Challenge Cards

twinkl

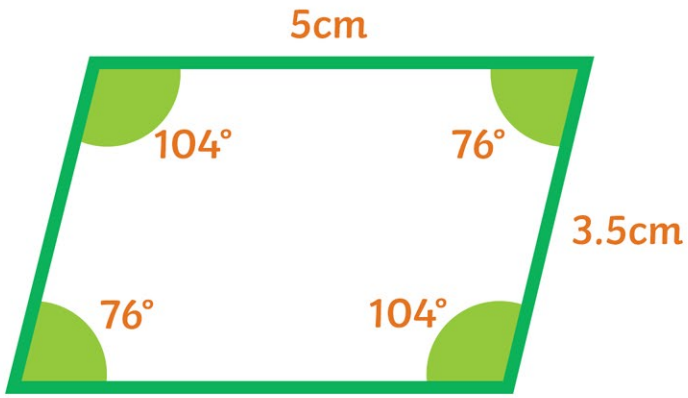

Here is a sketch of a quadrilateral not drawn to scale. Use your ruler and protractor to draw it to scale:

twinkl.co.uk

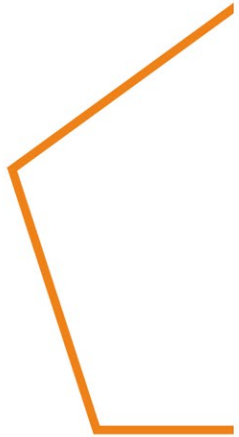

Complete this drawing of a regular pentagon using your ruler and protractor:

twinkl.co.uk

Draw a pentagon that has three right angles:

twinkl.co.uk

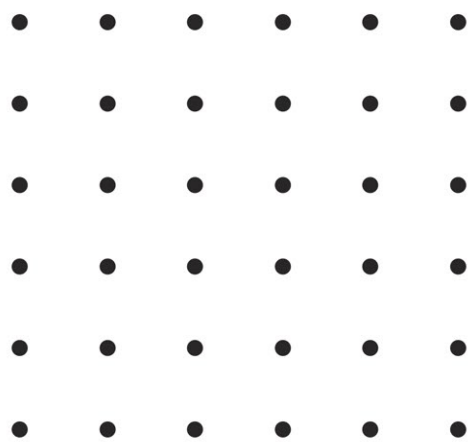

Draw a quadrilateral on this grid which has three acute angles:

twinkl.co.uk

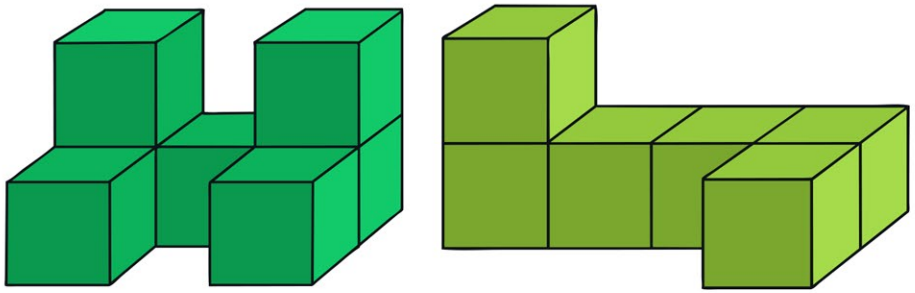

How many faces can be seen looking from this viewpoint on these cube models?

twinkl.co.uk

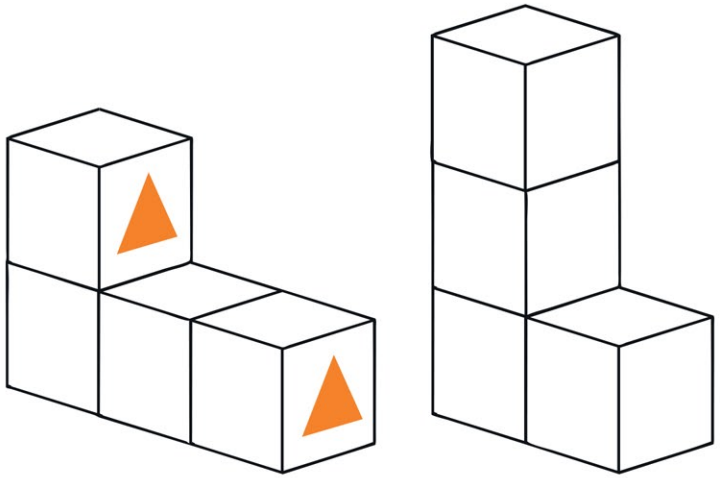

Draw the triangles in the correct places on this cube model after it has been moved:

twinkl.co.uk

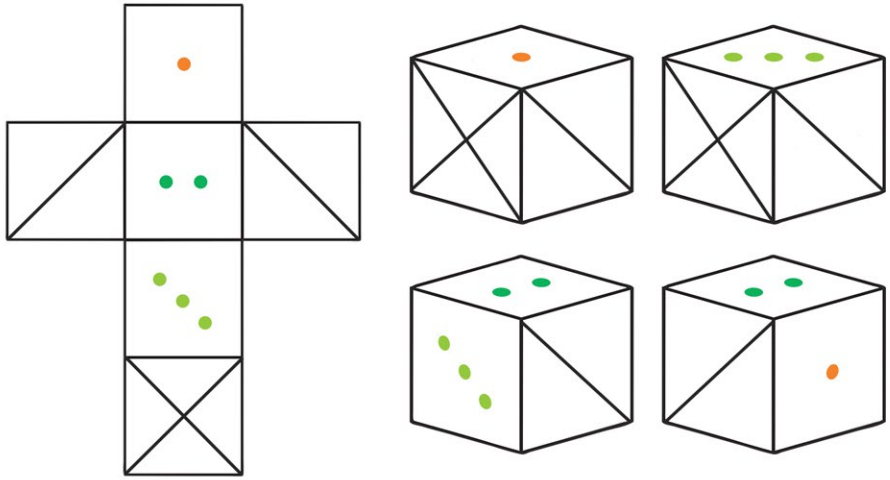

Which cube will this net form?

twinkl.co.uk

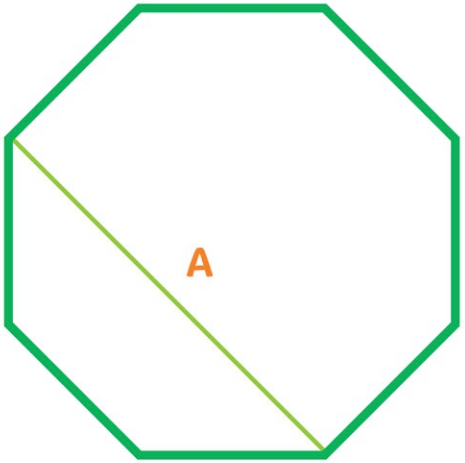

Join two vertices to make a line parallel to Line A:

twinkl.co.uk